Name

THE HEART & HOW TO HELP IT

Directions: Answer the following questions while watching the video.

1)

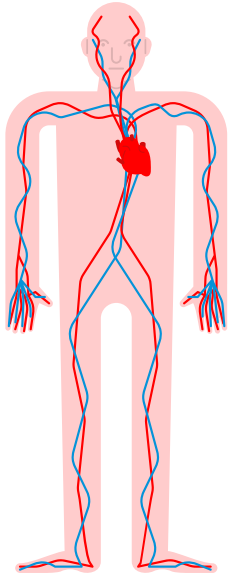

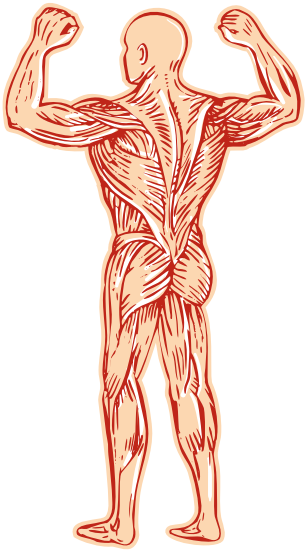

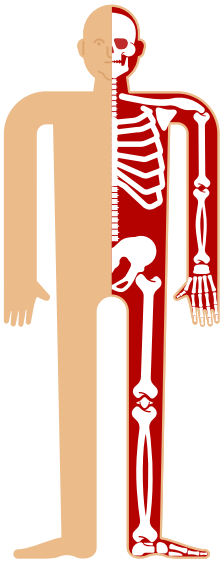

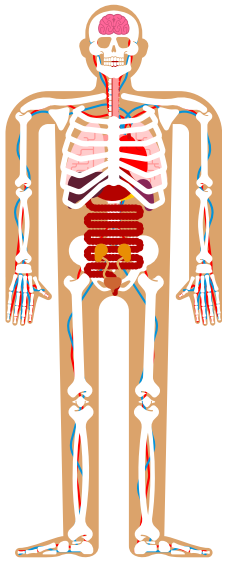

Identifying: Circle the picture that best represents the circulatory system. Once you do that, try to label the different parts of the circulatory system.

2)

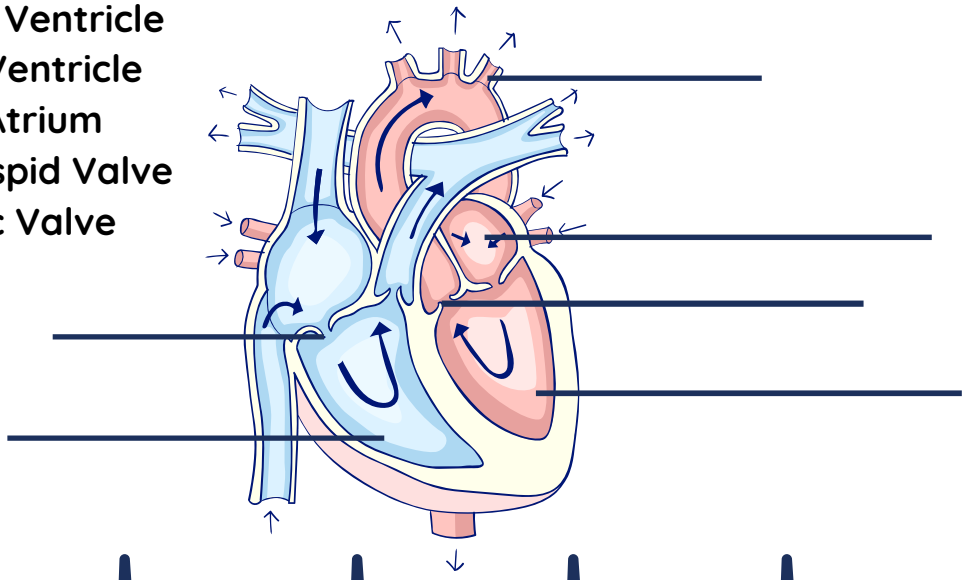

Labeling: Label the following on the heart:

- Right Ventricle
- Left Ventricle
- Left Atrium
- Tricuspid Valve
- Aortic Valve
- Aorta

Directions: While watching the video, fill in the blanks:

3) Matching:

___ deliver messages to the muscle tissue in the heart.
___ are like gates in the heart.
___ are the chambers on the top of the heart.
___ Blood travels from the heart through the _____onto the rest of the body.

A. Aorta
B. Valves
C. Atria
D. Nodes

4) Vocabulary:

In the heart, the _____ are located near the bottom, and they help pump blood to other parts of the body. The left _____ is located near the top of the heart.

5) Describing: What is the journey blood makes as it is pumped through the body.

Oxygen poor blood fills the right side of the heart then,_____
_____
_____
_____

6)Fill in the blanks:

You can remember the steps you take to help someone who is unconscious or not awake them by remembering the **3 C's:**

Check

Check the scene
- Scene is _____

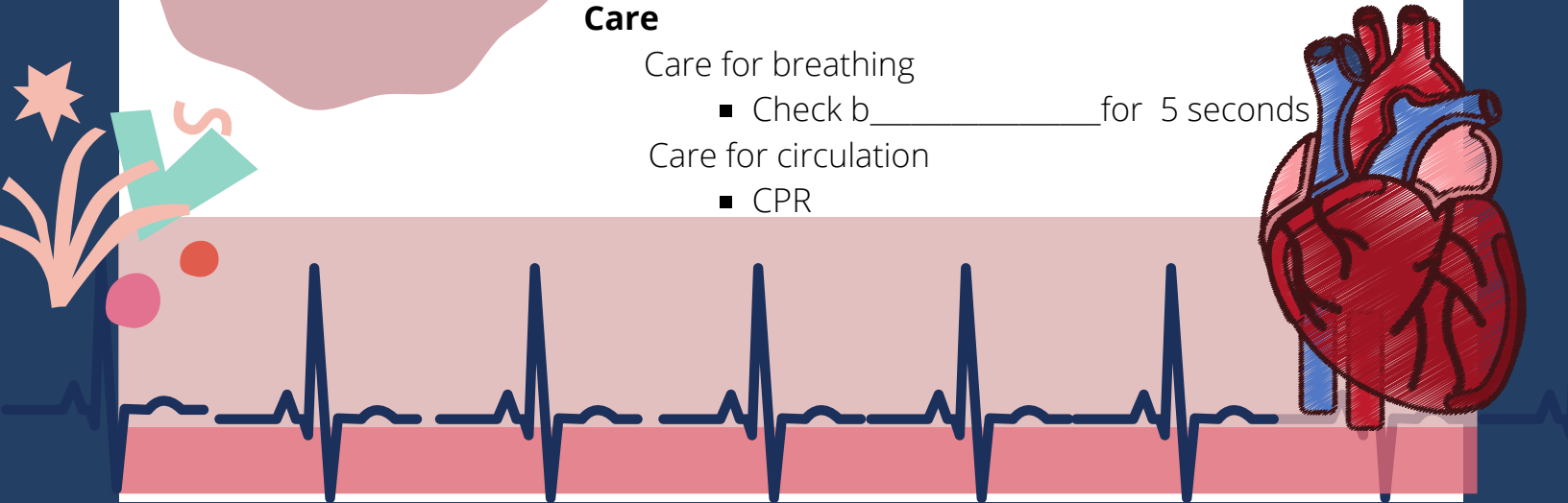

Check the person
- Hey hey are you _____?

Call

- Call for Help
- Call _____and ask for an AED

Care

Care for breathing
- Check b_____for 5 seconds

Care for circulation
- CPR

CPR STANDS FOR...

C_____
P_____
R_____

Name

THE HEART & HOW TO HELP IT

Directions: Answer the following questions while watching the video.

7)

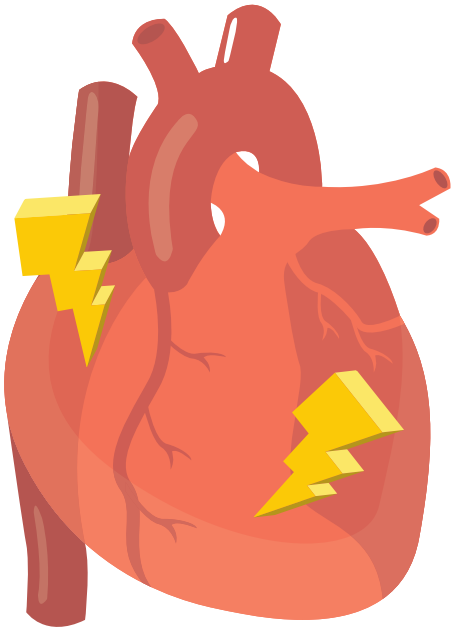

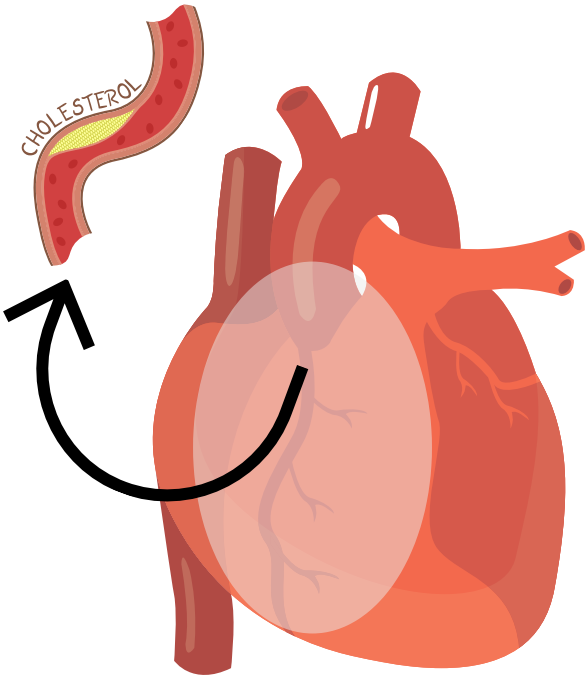

Identifying: Circle the picture that best represents a heart attack, and place a square around the picture that best represents cardiac arrest. Explain the difference between the two heart problems and the link between the two.

_____
_____
_____
_____

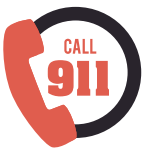

Circle the way(s) that we should respond:

_____
_____
_____
_____

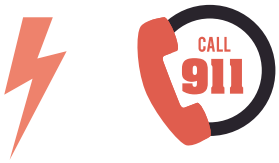

Circle the way(s) that we should respond

What is the link between these two heart conditions:

_____
_____
_____
_____